Fluency

How many? Count in 2s.

1 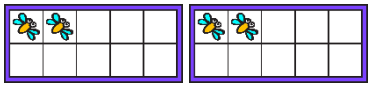

2 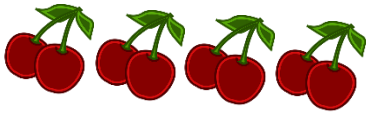

3 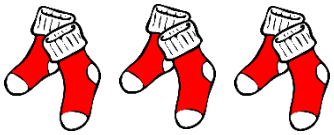

4 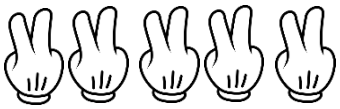

Word Problem

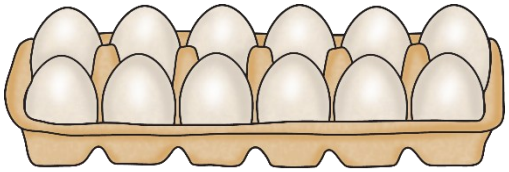

6 James has 12 eggs. He gets 2 more eggs. How many eggs does he have in total?

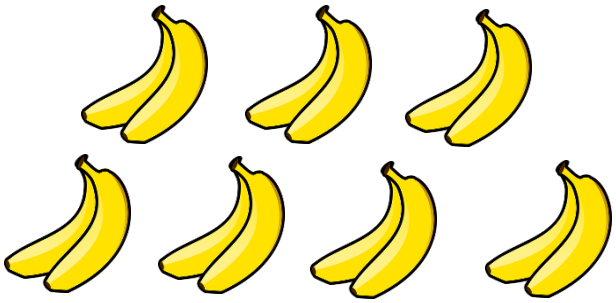

7 How many bananas are there?

Reasoning

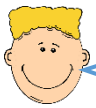

8 Jim says,

I would not say 15 when I count in 2s.

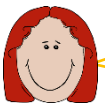

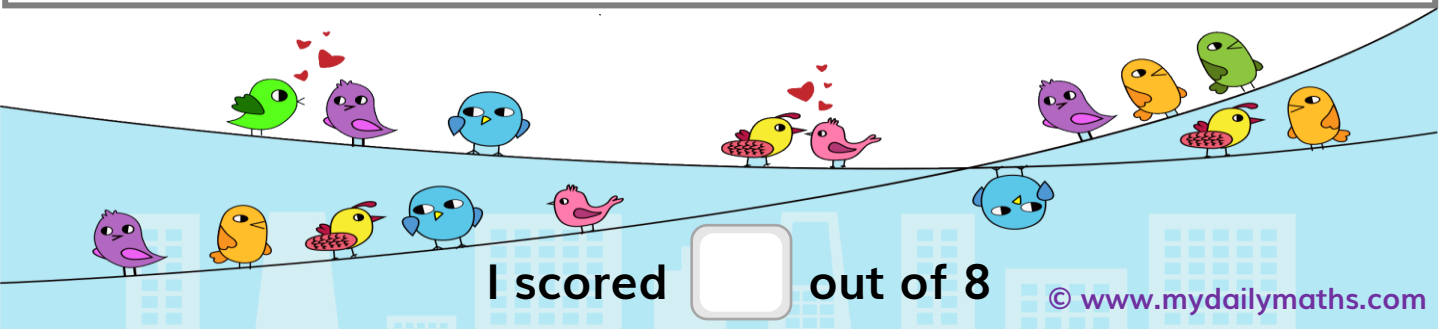

Sara says,

I would not say 17 when counted in 2s.

Who is correct? Explain why.

I scored ☐ out of 8

© www.mydailymaths.com