Fluency

Count in 2s. Write the missing numbers on the number line.

1. 2 4 6 8 10 ☐

2. 4 ☐ 8 10 ☐ 14

3. ☐ 10 ☐ 14 16 ☐

4. 14 ☐ ☐ 20 22 24

Word Problem

6.

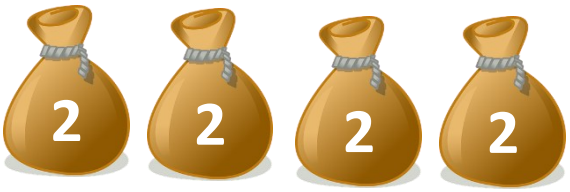

Sam had 2 coins in each bag. How many coins does Sam have in total?

7.

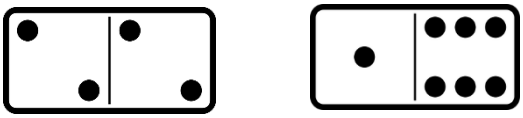

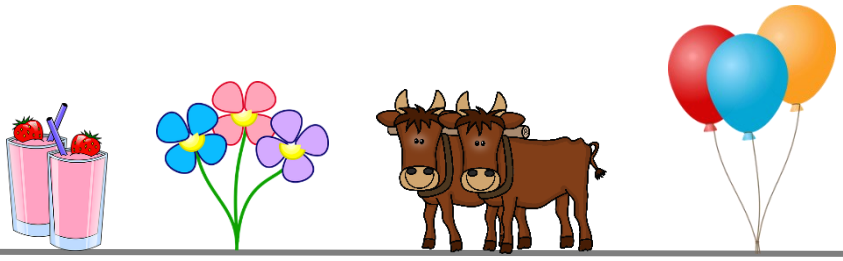

Circle the objects that we can count in 2s.

Reasoning

8. Tick the odd one out.

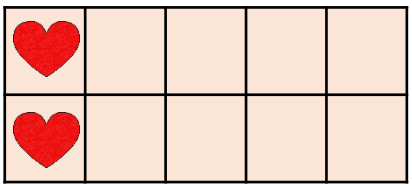

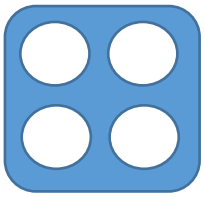

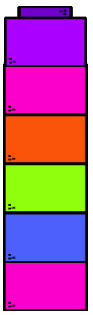

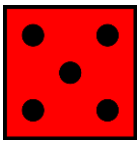

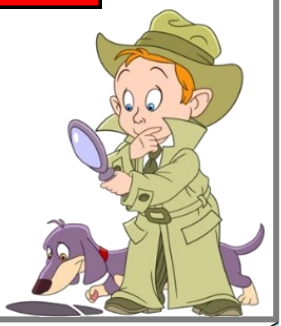

How do you know?

I scored ☐ out of 8

© www.mydailymaths.com