Fluency

Count in 2s. Write the missing numbers on the number line.

1. 5 10 15 20 25 ☐

2. 10 ☐ 20 25 30 ☐

3. 45 40 ☐ 30 ☐ 20

4. ☐ 20 ☐ 10 5 ☐

Word Problem

6.

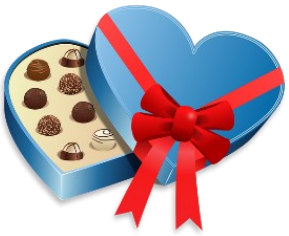

Zoe has 20 chocolates in a box. She ate 5 chocolates. How many chocolates are left?

7.

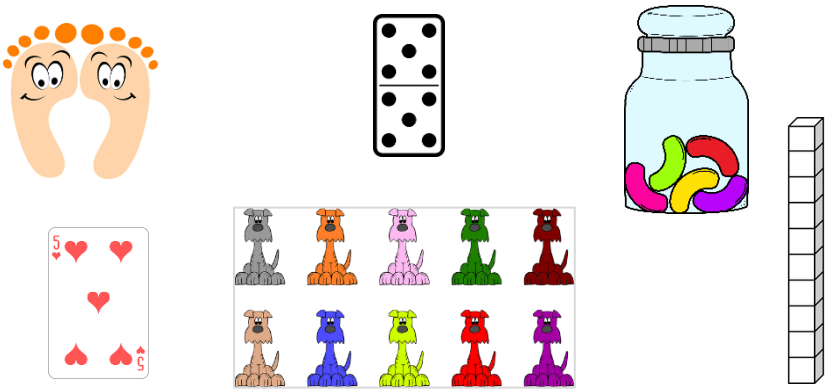

Cross what can not be counted in 5s.

Reasoning

8.

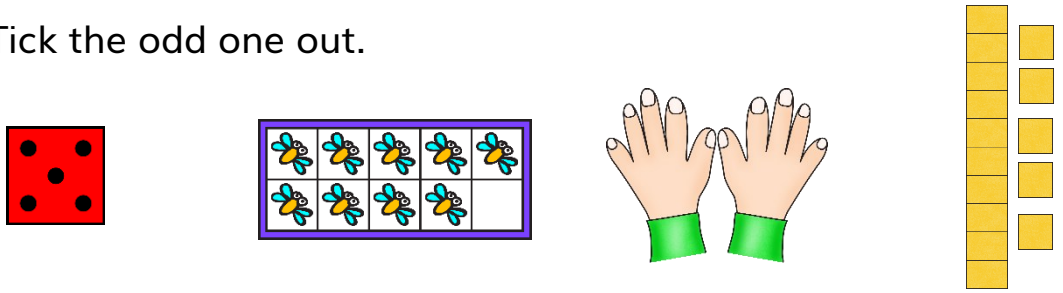

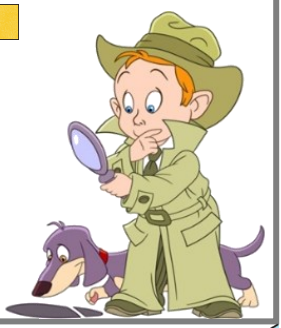

Tick the odd one out.

How do you know?

I scored ☐ out of 8

© www.mydailymaths.com