Fluency

How many? Count in 5s.

1 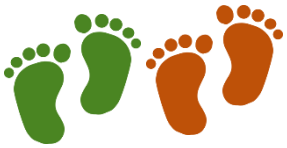

2 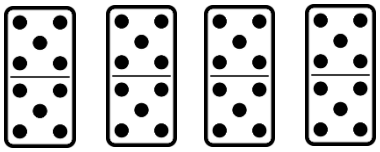

3 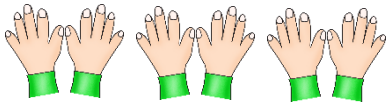

4 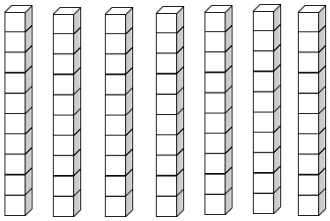

Word Problem

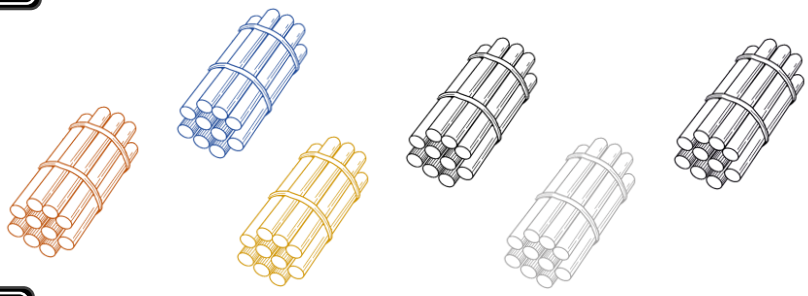

6 Circle 20 straws.

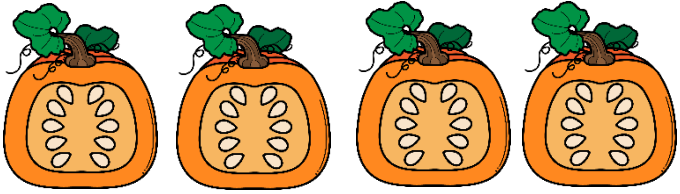

7 How many seeds are there altogether?

There are _____ seeds in a pumpkin.

There are _____ pumpkins.

There are _____ seeds in total.

Reasoning

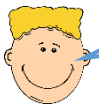

8 Jim says,

I have two 10p.

Sara says,

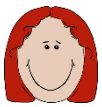

I have six 5p.

Who has more money. Explain why.

I scored ☐ out of 8

© www.mydailymaths.com