Fluency

1

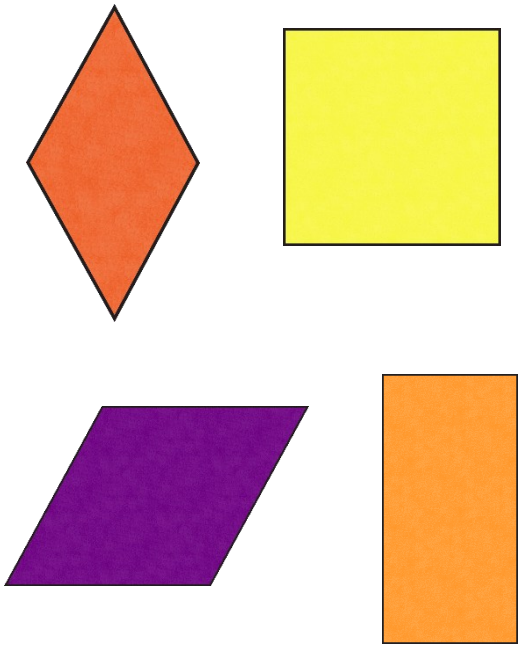

Draw lines to cut each shape into 4 equal quarters.

Word Problem

6

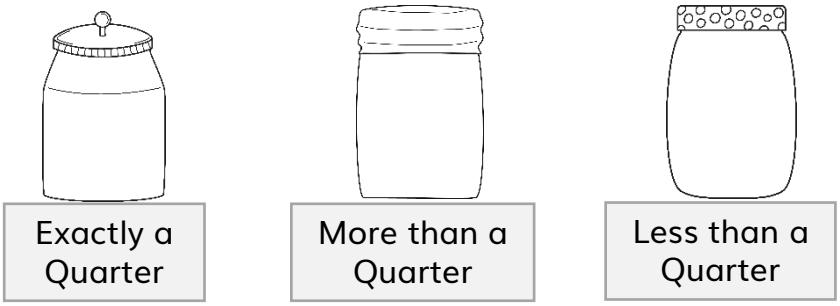

Read the label and colour each jar accordingly.

7

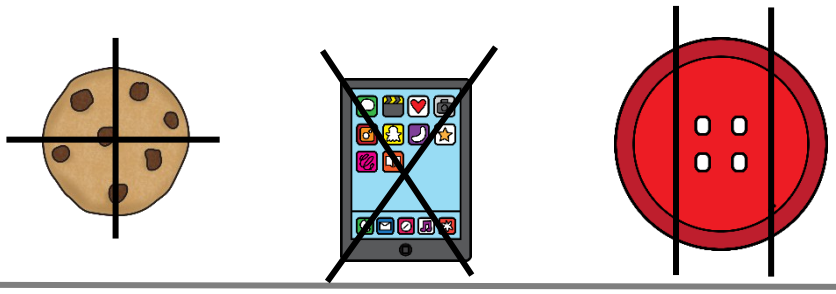

Circle the objects that have been split into four equal quarters?

Reasoning

8

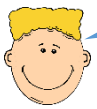

Jim says,

All the objects can be split into 4 equal parts.

True or false?

A. 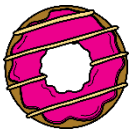

B. 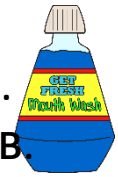

C. 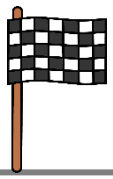

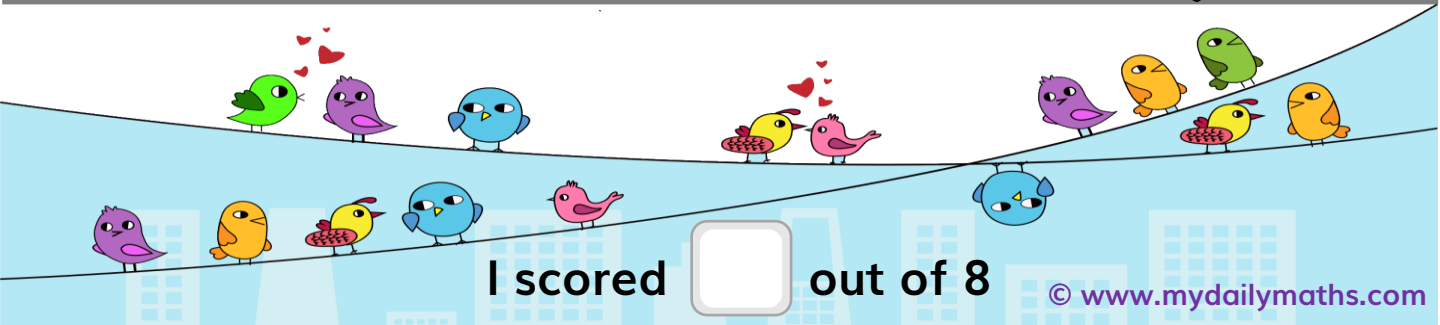

I scored ☐ out of 8

© www.mydailymaths.com