Fluency

Match each shape to its name.

1. Circle 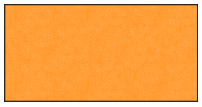
2. Pentagon 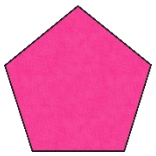
3. Rectangle 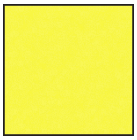
4. Octagon 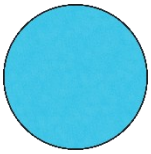
5. Square 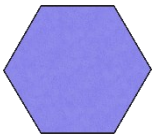

Word Problem

6.

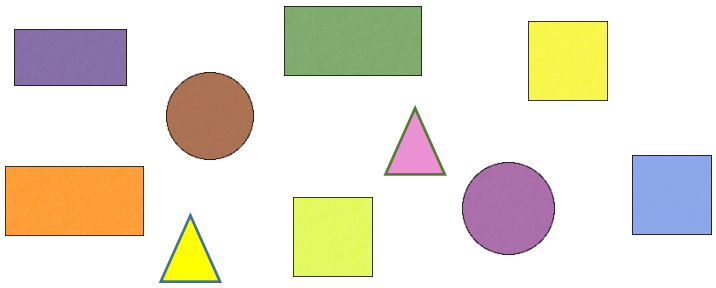

Circle the squares. Tick the rectangles.

7.

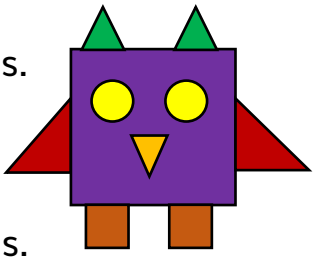

Count the shapes in the picture below and then complete the sentences.

There are _____ triangles.

There are _____ circles.

There are _____ squares.

Reasoning

8.

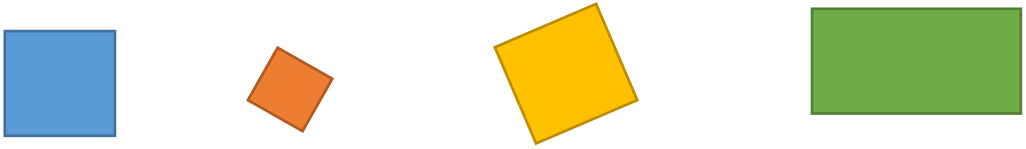

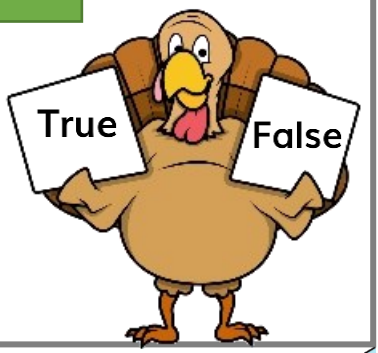

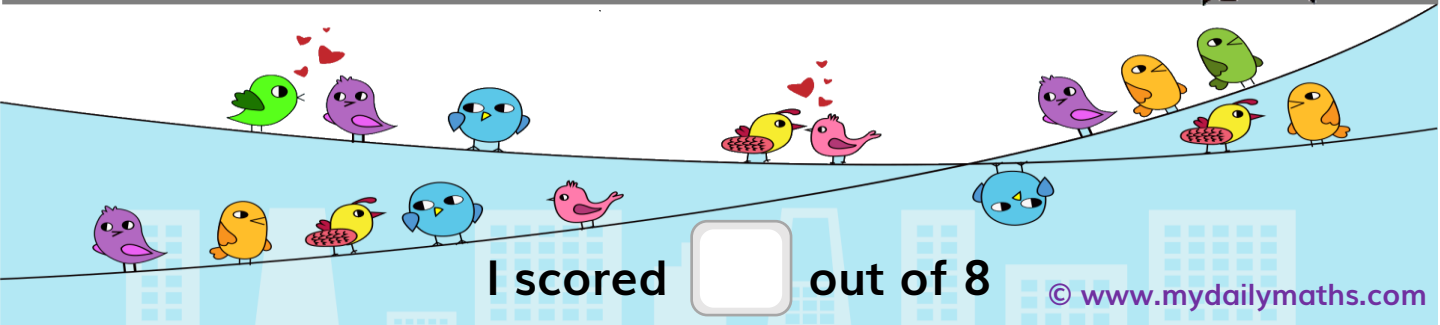

These are all squares.

True or false. Why?

I scored ☐ out of 8

© www.mydailymaths.com