Fluency

Colour in the shapes to continue the pattern.

1 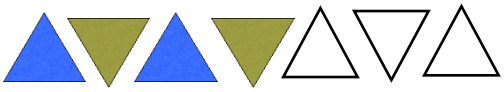

2 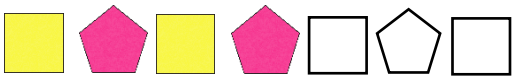

3 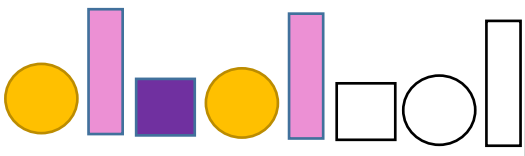

4 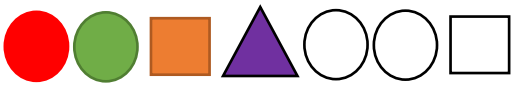

Word Problem

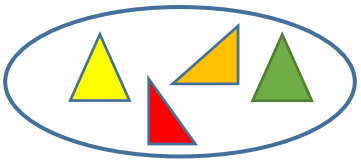

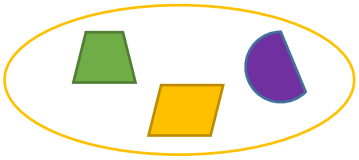

5 Match the groups of shapes to their names.

Not squares | Squares | Triangles

6 Kim says her shape has 8 vertices and 8 sides.
Write the name of the shape that Kim is thinking.

Reasoning

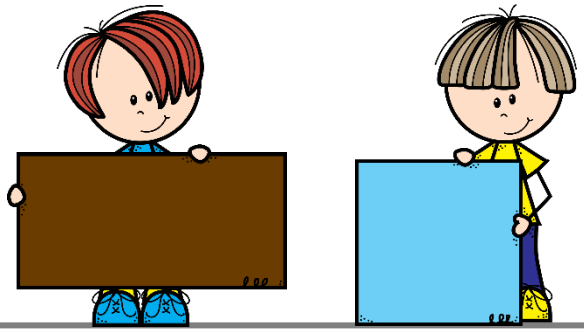

7 Look at the shapes below.

What is same? What is different?

I scored ☐ out of 7

© www.mydailymaths.com