Fluency

1 Complete the table.

Shapes	Vertices	Sides
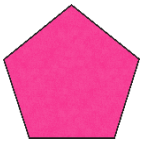		
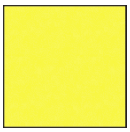		
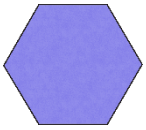		
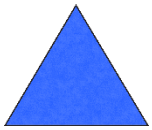		

Word Problem

2

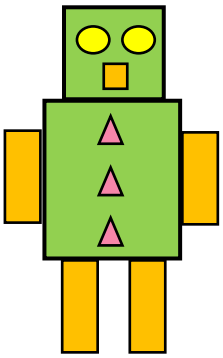

Complete the sentences to describe the picture below.

3 "I am a 2D shape. I have no vertices and one side." Which shape am I? Draw the shape and write its name.

Reasoning

4 Sara says "The next shape in the pattern will be pentagon."

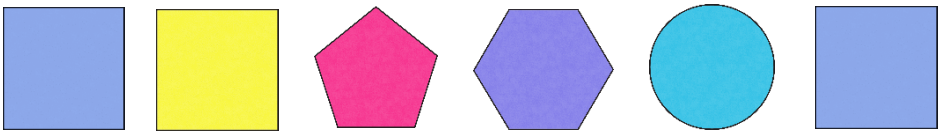

Is she correct? Convince me.

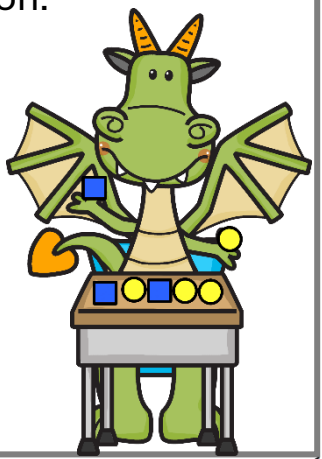

I scored ☐ out of 7

© www.mydailymaths.com